EXERCISE 3

1. Share a story for each picture.
   Then complete the subtraction equation.

(a)

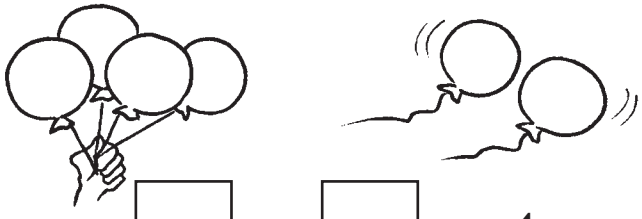

☐ – ☐ = 4

(b)

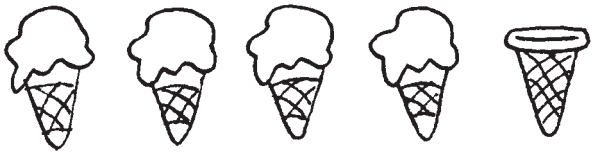

☐ – ☐ = 4

(c)

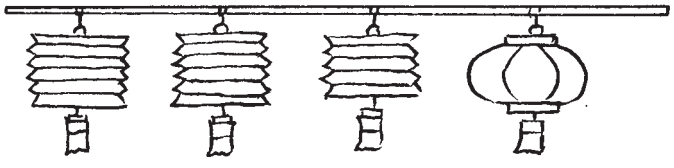

☐ – ☐ = 3

(d)

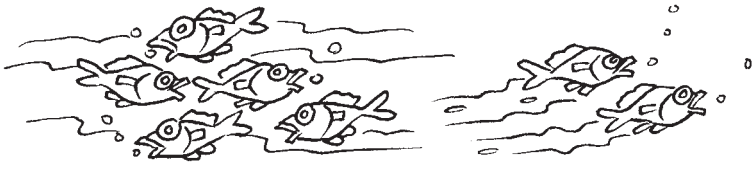

☐ – ☐ = 5

EXERCISE 12

1. Subtract.

11 – 2 = _____

12 – 3 = _____

13 – 4 = _____

14 – 5 = _____

15 – 6 = _____

16 – 7 = _____

17 – 8 = _____

18 – 9 = _____

19 – 10 = _____

2. Subtract.

11 – 3 = ___

12 – 4 = ___

13 – 5 = ___

14 – 6 = ___

15 – 7 = ___

16 – 8 = ___

17 – 9 = ___

18 – 10 = ___

EXERCISE 19

1.

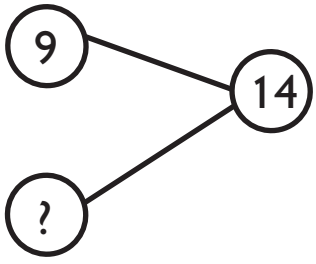

Yen had 9 hair clips.
   She bought more hair clips.
   She now has 14 hair clips.
   How many hair clips did she buy?

   Write an equation for this story.

   □ ○ □ □

   Yen bought _____ hair clips.

2. Justin had some paper airplanes.
   His father gave him 7 paper airplanes.
   He now has 19 paper airplanes.
   How many paper airplanes did Justin have at first?

   Write an equation for this story.

   □ ○ □ □

   Justin had _____ paper airplanes at first.

3. Joaquin had 16 picture cards.
   His aunt gave him 3 picture cards.
   How many picture cards does he have now?

   Write an equation for this story.

   □ ○ □ □

   Joaquin has _____ picture cards now.

EXERCISE 4

1.

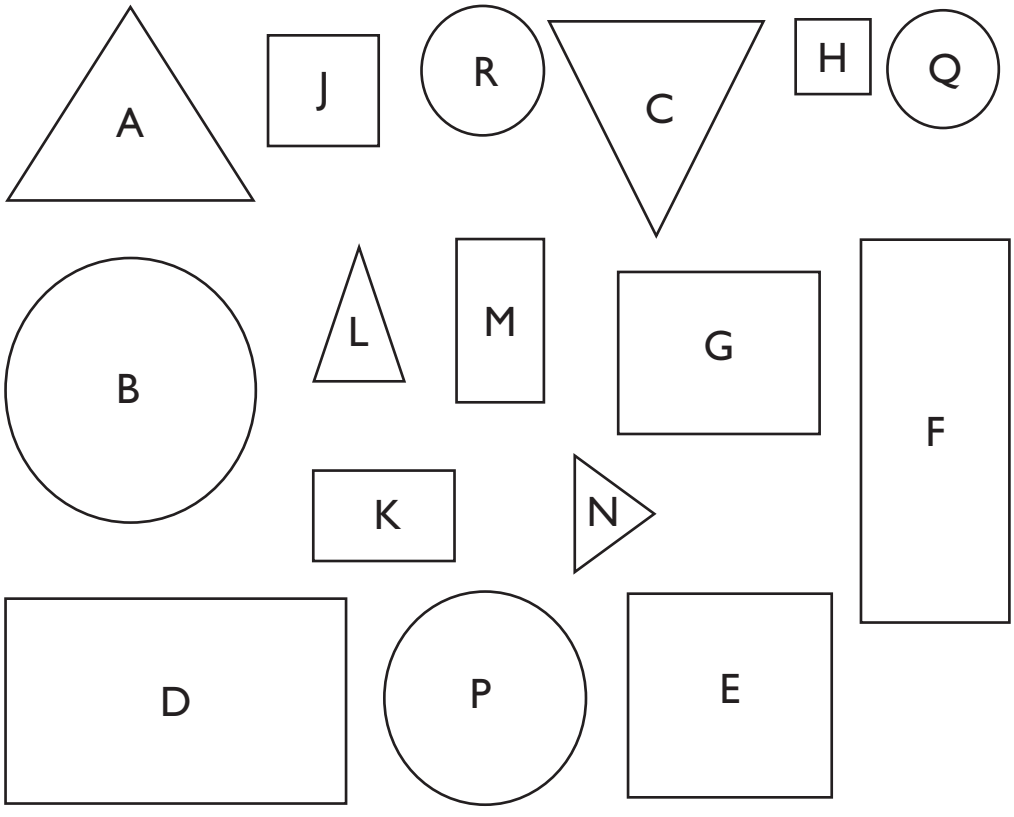

Group the shapes in different ways.

(a) Group them by shape. Write the letters in the boxes.

circles	triangles	squares	rectangles

(b) Group them by size. Write the letters in the boxes.

big	small

REVIEW 10

1.

Ryan's Toys			
● ● ● ● ●	● ● ●	● ● ● ● ● ●	● ● ● ●
Boat	Car	Airplane	Soldier

Each ● stands for 1 toy.

Fill in the blanks.

(a) Ryan has _____ airplanes.

(b) He has _____ more boats than cars.

(c) He has _____ fewer soldiers than airplanes.

(d) He has _____ toys altogether.