Unit 17 Compare Numbers

Look at the pictures and write the correct numbers in the box.

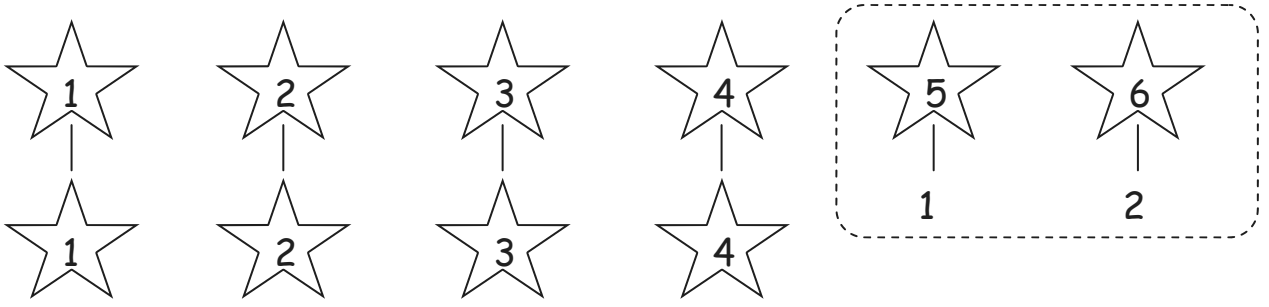

6 is _____ more than 4.

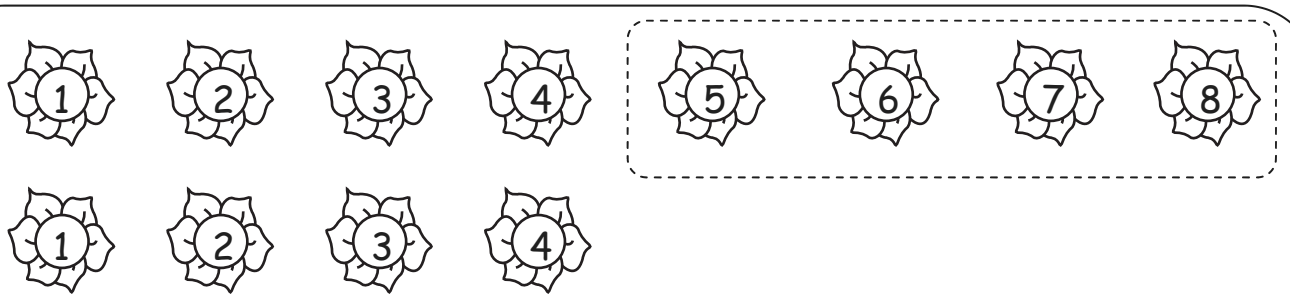

8 is _____ more than 4.

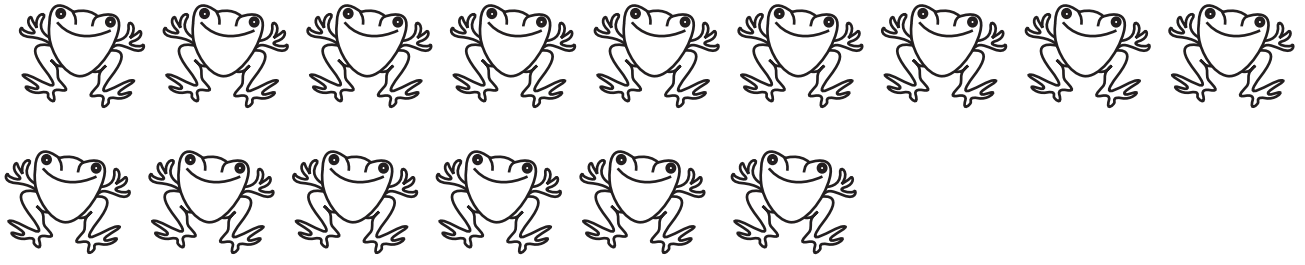

9 is 3 more than _____.

Concept: Compare numbers.
Introduction: Write down two numbers within 10. Have the child use objects such as counters to find out which number is more and how much more.