2.

Solid figure	Number of faces	Number of edges	Number of vertices
1. 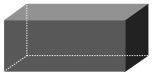 rectangular prism	_____ faces	_____ edges	_____ vertices
2. 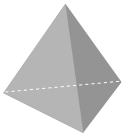 pyramid	_____ faces	_____ edges	_____ vertices
3. 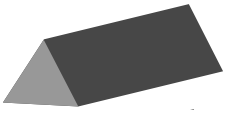 prism	_____ faces	_____ edges	_____ vertices
4. 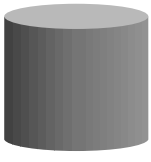 cylinder	_____ faces	_____ edges	_____ vertices
5. 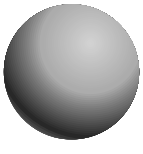 sphere	_____ faces	_____ edges	_____ vertices