Name: _____ Class: _____ Date: _____ Points ___/10

Test B

Unit 2: Number Bonds

Chapter 1: Making Number Stories

Circle the correct option, **A**, **B**, **C** or **D**.

1. ● ● ● ● and ● ● make _____.

A 3 **C** 6

B 5 **D** 7

2.

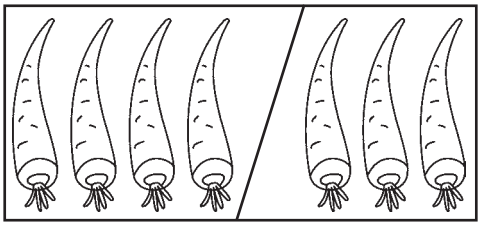

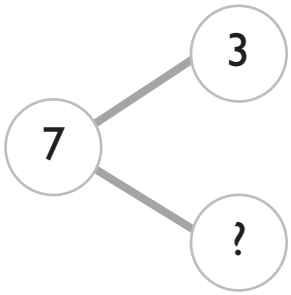

What is the missing number?

A 3 **C** 5

B 4 **D** 6

3.

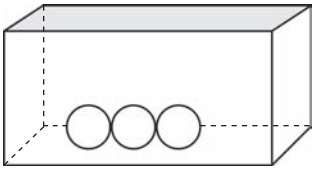

How many marbles does Tom have to place in the box to make 10?

A 5 **C** 7

B 6 **D** 8

4.

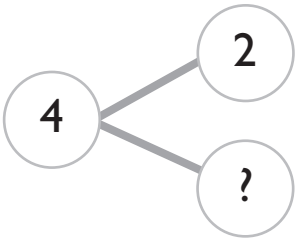

What is the missing number?

A 2 **C** 4

B 3 **D** 5

© 2008 Marshall Cavendish International (Singapore) Private Limited